Reading Timetables

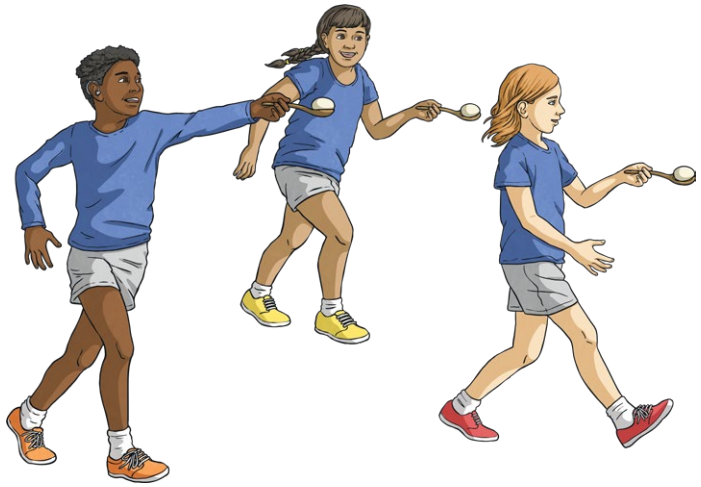

Use the timetables to answer the following questions.

Sports Day	
Event	**Time**
Short Races	**11:00 a.m.**
Egg and Spoon Races	**11:20 a. m.**
Sack Races	_____
Long Races	**12:00 p.m.**
Lunch	**12:30 p.m.**
Teachers' Race	**1:00 p.m.**
Prizes	**1:30 p.m.**
Hometime	**2:00 p.m.**

a) How long do the short races last?

_____

b) The egg and spoon races last for 25 minutes. What time will the sack races start?

_____

c) Sarah's dad arrived at 11:00 a.m. and stayed until lunch time. How long did he stay?

_____

d) How long did Sports Day last in total?

_____

Reading Timetables

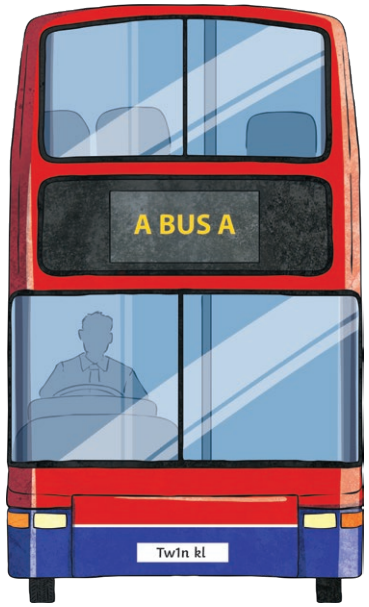

Use the timetables to answer the following questions.

Bus Timetable	
Bus Stop	**Time**
Swords	**10:15 a.m.**
Santry	**10:35 a.m.**
Drumcondra	**10:50 a.m.**
O'Connell Street	**10:55 a.m.**
Ringsend	**11:10 a.m.**
Sandymount	**11:20 p.m.**

How long does it take to get from:

a) Swords to Santry? _____

b) Drumcondra to O'Connell Street? _____

c) Ringsend to Sandymount? _____

2. How long does it take to get from:

a) Santry to Ringsend? _____

b) O'Connell Street to Sandymount? _____

c) Swords to Sandymount? _____

Reading Timetables

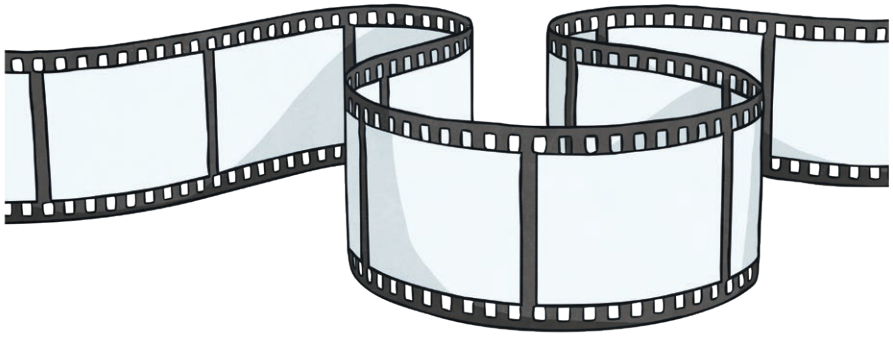

Use the timetables to answer the following questions.

Cinema Times		
Film	**Time**	**Duration**
The Fairy Tree	**4:00 p.m.**	_____
Charlie's Day Out	**6:30 p.m.**	**100 minutes**
Galaxy Warriors	**7:15 p.m.**	**105 minutes**
The Dealbreaker	**9:00 p.m.**	**120 minutes**

1. Calculate the duration of the films in hours and minutes.

   a) Charlie's Day Out

   _____ hours and _____ minutes

   b) Galaxy Warriors
   _____ hours and _____ minutes

   a) The Dealbreaker
   _____ hours and _____ minutes

2. Daisy went to see 'The Fairy Tree'. The film finished at 5:10 p.m. How long was the film in minutes? Add the duration to complete the timetable.

3. Max's family went to see 'The Dealbreaker'. What time did the film end?

   _____

Reading Timetables **Answers**

Use the timetables to answer the following questions.

a) How long do the short races last?

20 minutes

b) The egg and spoon races last for 25 minutes. What time will the sack races start?

11:45 a.m.

c) Sarah's dad arrived at 11:00 a.m. and stayed until lunch time. How long did he stay?

An hour and a half / 90 minutes

d) How long did Sports Day last in total?

Three hours

Reading Timetables **Answers**

Use the timetables to answer the following questions.

1. How long does it take to get from:

   a) Swords to Santry? **20 minutes**

   b) Drumcondra to O'Connell Street? **5 minutes**

   c) Ringsend to Sandymount? **10 minutes**

2. How long does it take to get from:

   a) Santry to Ringsend? **35 minutes**

   b) O'Connell Street to Sandymount? **25 minutes**

   c) Swords to Sandymount? **1 hour and 5 minutes**

Reading Timetables **Answers**

Use the timetables to answer the following questions.

Cinema Times		
Film	**Time**	**Duration**
The Fairy Tree	**4:00 p.m.**	**70 minutes**
Charlie's Day Out	**6:30 p.m.**	**100 minutes**
Galaxy Warriors	**7:15 p.m.**	**105 minutes**
The Dealbreaker	**9:00 p.m.**	**120 minutes**

Calculate the duration of the films in hours and minutes.

a) Charlie's Day Out

1 hour and **40** minutes

b) Galaxy Warriors
1 hours and **45** minutes

a) The Dealbreaker
2 hours and **0** minutes

2. Daisy went to see 'The Fairy Tree'. The film finished at 5:10 p.m. How long was the film in minutes? Add the duration to complete the timetable.

3. Max's family went to see 'The Dealbreaker'. What time did the film end?
11:00 p.m.